NATIONAL UNIVERSITY OF MODERN LANGUAGES

FACULTY OF SOCIAL SCIENCES

DEPARTMENT OF ISLAMIC THOUGHT AND CULTURE

GAT-General

Fall – 20….

MPhil Islamic Studies

Roll#	
Name:	
F/Name	

Official Use

	English	Analytical	Quantitative	Subject Objectives	Subject Subjective	Total
Total Marks	**25**	**25**	**25**	**25**	**25**	**125**
Obtained Marks						

1- Expert Signature ……

2- Expert Signature ……

NATIONAL UNIVERSITY OF MODERN LANGUAGES

Department of Islamic Studies

GAT-General Test for MPhil Islamic Studies

Instruction: **Time allowed 2 Hours**

I. Attempt all MCQs, which carry equal marks
II. Over writing/Whitener is not allowed
III. Use black/blue ball point to encircle the relevant option
IV. Write your roll number on the given space

English Verbal Expression 25 Marks

1. Do you know the reason _____ his absence.
   a) On
   b) Of
   c) For
   d) None of these
2. Eggs are sold_____ the dozen
   a) At
   b) To
   c) By
   d) In
3. She has great affection _____her grandchildren.
   A. Within
   B. Into
   C. Against
   D. for
4. She was running short _____time.
   A. at
   B. of
   C. with
   D. for
5. We have been looking for a new flat _____ages.
   A. since
   B. for
   C. during
   D. in
6. He was astonished _____ his failure.
   A. with
   B. for
   C. in
   D. at
7. I am glad _____ your success.
   A. to
   B. for
   C. of
   D. none of these
8. You must adhere _____ you promise.
   A. for
   B. on
   C. to
   D. of

9. Ahmad resign from job _____ January.
   A. in
   B. on
   C. at
   D. none of these
10. My sister is bad _____ maths.
   A. in
   B. with
   C. at
   D. from

Choose the word nearest in the meaning to the given word:

11. Wrath
   a) Violence
   b) Anger
   c) Hatred
   d) Jealousy
12. Abandon
   a) Neglect
   b) Condense
   c) Discontinue
   d) Abscond
13. Brief
   a) Small
   b) Short
   c) Little
   d) Limited
14. Obstinate
   a) Agree
   b) Scorn
   c) Stubborn
   d) Soft
15. Trail
   a) To chase
   b) To fix
   c) To divert
   d) To disturb

Choose the word opposite in meaning to the given word:

16. Military
   a) Civil
   b) Militant
   c) Civility
   d) Coup
17. Timid
   a) Gentle
   b) Tired
   c) Brave
   d) Snicker
18. Exodus
   a) Departure
   b) Typical
   c) Stay
   d) Normal

19. Hypocritical
    a) Gentle
    b) Sincere
    c) Amiable
    d) Dependable

20. Essential
    a) Extra
    b) Noughts
    c) Minors
    d) Trivial

Analogies

21. Air is to fly as water is to _____
    a) Swim
    b) Float
    c) Sink
    d) Drink
22. Oil is to seed as butter is to _____
    a) Goat
    b) Cows
    c) Milk
    d) Ghee
23. Horse is to mare as fox is to _____
    a) Lioness
    b) Tigress
    c) Vixen
    d) Cub
24. Breakfast is to lunch as lunch is to _____
    a) Dinner
    b) Breakfast
    c) Meal
    d) Fast
25. Venus is mars as Jupiter is to _____
    a) Pluto
    b) Uranus
    c) Neptune
    d) Mercury

Analytical Reasoning (25)

Questions 1- 4

In each of the following questions find out the alternative which will replace the question mark.4

1. Conference : Chairman :: Research Journal : ?

A. Reporter

B. Distributor

C. Printer

D. Editor

2. Melt : Liquid :: Freeze : ?

A. Ice

B. Condense

C. Solid

D. Force

3. College : Student :: Hospital : ?

A. Nurse

B. Doctor

C. Treatment

D. Patient

4. Peace : Chaos :: Creation : ?

A. Build

B. Construction

C. Destruction

D. Manufacture

5. If $A < B$, $B < A$ and $C < B$ Then, which from the following statements is true?

A. $C < A$

B. $A\ C =$

C. $B = C$

D. $A\ C <$

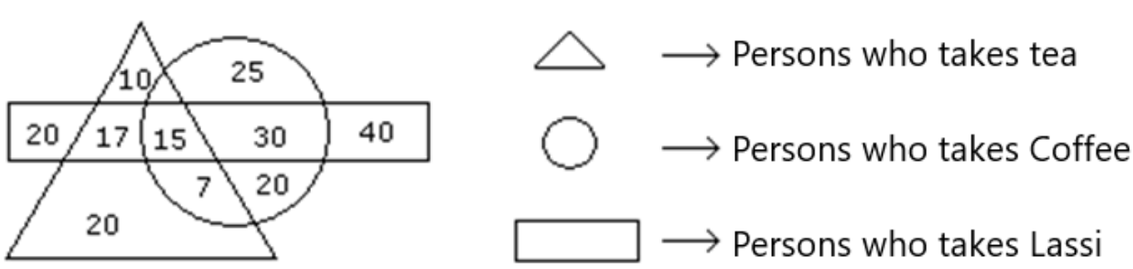

Questions. No: 6-10

Directions to Solve: Study the diagram given below and answer each of the following questions.

6. How many persons who take tea and Lassi but not coffee?

A. 20

B.17

C. 25

D. 15

---

7. How many persons are there who take both tea and coffee but not Lassi ?

A.22
B. 17

C. 7

D. 20

8. How many persons take Lassi?

A. 100

B. 82

C. 92

D. 122

9. How many persons are there who takes only coffee ?

A. 90

B. 45

C. 25

D. 20

10. How many persons takes all the three ?

A. 20

B. 17

C. 25

D. 15

11.

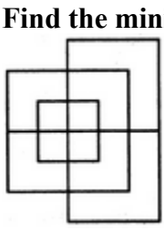

Find the minimum number of straight lines required to make the given figure.

A. 13

B. 15

C. 17

D. 19

12. Arrange the words given below in a meaningful sequence.

1. Key 2. Door 3. Lock

4. Room 5. Switch on

A. 5, 1, 2, 4, 3

B. 4, 2, 1, 5, 3

C. 1, 3, 2, 4, 5

D. 1, 2, 3, 5, 4

Questions 13-15

In each problem, out of the five figures marked (1), (2), (3), (4) and (5), four are similar in a certain manner. However, one figure is not like the other four. Choose the figure which is different from the rest.

13.

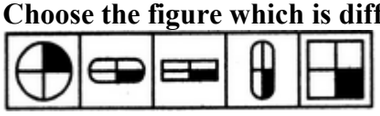

Choose the figure which is different from the rest.

(1) (2) (3) (4) (5)

A. 1

B. 2

C. 3

D. 4

E. 5

14.

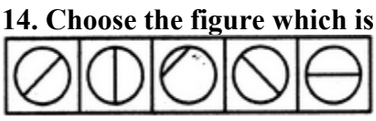

Choose the figure which is different from the rest.

(1) (2) (3) (4) (5)

A. 1

B. 2

C. 3

D. 4

E. 5

15.

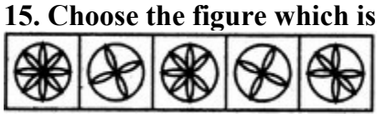

Choose the figure which is different from the rest.

(1) (2) (3) (4) (5)

A. 1

B. 2

C. 3

D. 4

E. 5

Questions 16-19

A builder will build five houses in New Housing Scheme on a street that currently has no houses. The builder will select from seven different models of houses— L,M,N,O,P,Q and R. The Development Authority has placed the following restrictions on the builder: No model can be selected for more than one house. Either model O must be selected or model R must be selected, but both cannot be selected. If model Q is selected, then model N cannot be selected. If model M is selected, then model O cannot be selected.

16. If model M is one of the models selected for the street, then which of the following models must also be selected?

(A) L
(B) O
(C) P
(D) Q
(E) R

17. If L, M and P are three of the models selected for the street, then which of the following must be the other two models selected?

(A) N and O
(B) N and Q
(C) N and R
(D) O and Q
(E) Q and R

18. Which of the following is an acceptable combination of models that can be selected for the street?

(A) L, M, N, P, Q
(B) L, M, P, Q, R
(C) L, N, P,Q, R
(D) M, N, O, P, Q
(E) N, O, P, Q, R

19. The model R is one model not selected for the street, then the other model NOT selected must be which of the following?

(A) L
(B) M
(C) N
(D) O
(E) P

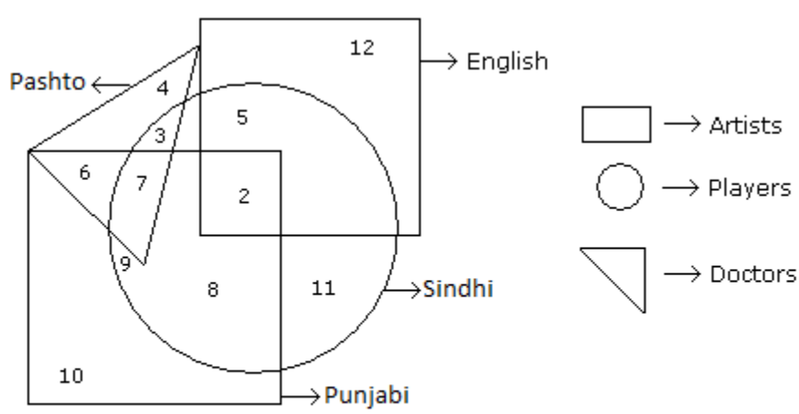

Questions: 20-9
Directions to Solve
In the following figure small square represents the persons who know English, triangle to those who know Pashto, big square to those who know Punjabi and circle to those who know Sindhi. In the different regions of the figures from 1 to 12 are given.

20. How many persons can speak English and Sindhi both the languages only ?

A. 5

B. 8

C. 7

D. 18

---

21. How many persons can speak Pashto and Punjabi both ?

A. 10

B. 11

C. 13

D. None of these

22. How many persons can speak only English ?

A. 9

B. 12

C. 7

D. 19

23. How many persons can speak English, Sindhi and Punjabi?

A. 8

B. 2

C. 7

D. None of these

24. How many persons can speak all the languages ?

A. 1

B. 8

C. 2

D. None

25.

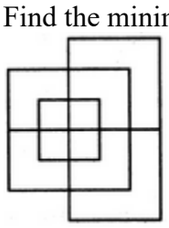

Find the minimum number of straight lines required to make the given figure.

A. 13

B. 15

C. 17

D. 19

Quantitative (25)

1. 10% of 200 is
A. 20
B. 40
C. 10
D. 30

2. The first five multiples of 11
(A) 11,22,33,45,55
(B) 11,23,33,44,56
(C) 11,22,33,44,55
(D) 11,20,30,40,50

3. 80 ×230

A. 16000
(B) 15400
(C) 18400
(D) 19200

4. 3200÷40

A. 70
(B) 80
(C) 60
(D) 100

5. The value of X is 9 + 8 – 5 = 2 ×,

A. 6
(B) 8
(C) 10
(D) 12

6. If Murtaza purchased a book of 1000 and then sold it at the price of 1500. Find out profit percentage

A. 80%
(B) 40%
(C) 25%
(D) 50%

7. Zainab is three times older than Salma. The sum of their age is 16. What is the product of their ages?

A. 30
(B) 68
(C) 58
(D) 48

8. Aslam is 3 years old. His sister Hina is three times older than him. What will be age of her sister when he reaches the age of 11

A. 17
(B) 15
(C) 19
(D) 13

9. There are 80 boys in a class of 200 students. What is the percentage of boys in the class?

A. 20%
(B) 40%

(C) 15%
(D) 30%

10. Each packet of washing powder carries a token and 4 token can be exchanged for free packet, How many free packets will I receive if I buy sixty four packets?

A. 16
(B) 10
(C) 12
(D) 14

11. Find the next number in the given series. 15, 31, 63, 127, ?

A. 276
(B) 255
(C) 155
(D) 187

12. Find out missing number in the given series 132, 156, ?, 210, 240,

A. 182
(B) 180
(C) 176
(D) 190

13. Find the number which is divisible by 7 but not by 14

A. 21
(B) 28
(C) 56
(D) none of these

14. Ali and Akber have 24 ball in total. Ali has three times more than Akbar how much has Akbar ball?

A. 8
(B) 6
(C) 5
(D) 3

15. If 6 men can complete a work in 15 hours. Then how many hours it will take if 10 men working on the same speed completes the work?

A. 7
(B) 8
(C) 9
(D) 10

16. A train traveled a distance of 6,000 km from Lahore to Karachi in 22 hours. And during travel from Karachi to Lahore the train got late due to engine failure and reached Lahore in 28 hours. What is the average speed of train?

A. 180 km/hr
(B) 200 km/hr
(C) 220 km/hr
(D) 240 km/hr

17. $\frac{7}{8}$ of 96 is
A. 72
(B) 76
(C) 80
(D) 84

18. $4 + 4 - 4 \times 4 \div 4 = ?$
A. 0

(B) 1
(C) 4
(D) 8

19. 8×5-4=

A. 32
(B) 40
(C) 36
(D) 44

20. What comes next in the sequence: 7, 14, 21____35, 42,?

A. 29
(B) 22
(C) 24
(D) 28

21. 05 Marks
Khalid left a property worth Rs 315000/. His family had to pay off a debt of Rs 15000/. The rest of money was distributed between a son and a daughter. How much did each child receive if share of a son was double than that of a daughter?

Subject Based Objective Part (25)

1. **The Book "al-Itqan fi 'Ulum al-Quran" is compiled by …?**

   A- B- Ibn Jarir Tabri

   B- Jalal ud Din Suyuti

   C- Hafiz Ibne Kahtir

   D- Fakhar ud Din Razi

2. **Salat-ul -Khasoof is offered at the time of _____?**

   A. Lunar eclipse
   B. Solar eclipse
   C. Earthquake
   D. Heavy rain

3. **What do you mean by Nasakh fil Quran?**

   A. Repetition

   B. Distortion

   C. Abrogation

   D. Fabrication

4. **In which surah the world "Khatamun Nabiyyen" is mentioned?**

   A. Surah Al- Baqarah

   B. Surah Al- Nisa

   C. Surah Al- Ahzab

   D. Surah Al- Waqia

5. **The Major theme of the book "al-Munqidh min al-Dalal" is ……**

   A. Seerah

   B. Mysticism

   C. Culture

   D. Philosophy

6. **The Book "Sahifa Sadiqah" is referred to …….**

   A. Hazrat Abdullah bin Abbas

   B. Hazrat Abdullah bin Umar

   C. Hazrat Abdullah bin 'Amr

   D. Hazrat Abdullah bin Masood

7. **Who was the last ruler of Othman Empire?**

   A. Sultan Abdul Aziz

   B. Sultan Abdul Hameed

   C. Sultan Suleiman Qanoni

   D. Muhammad Al-Fateh

8. **Who was the first ruler of Abbasid Caliphate?**

   A. Abual-Abbas as-Saffah

   B. Haroon ur Rasheed

   C. Mamoon ur Rasheed

   D. Abu Jafar al- Mansur

9. **Imam Zufar bin Hudhail was the student of …?**

A. Imam Bukhari

B. Imam Muslim

C. Imam Abu Hanifa

D. Imam Ahmad Bin Hunbal

10. Who is author of this book "the rise and decline of Muslims and its effect on mankind"?

A. Moulana Moududi

B. Syed Abul Hasan Ali Nadvi

C. Dr. Mahmud Ghazi

D. Shah Wali Allah

11. **The book "Kashaf al-Mahjoob" is written by…….**

A. Sheikh Abdul Qadir Jilani

B. Sheikh ali bin Usman Hajviri

C. Sheikh Baha Uddin Zakria

D. Sheikh Muddad Alif Sani

12. Imam Shaf'i is writer of the Book……

A. Kitab al-Umm

B. Kitan al-Shifa

C. Kitab al-Sear

D. Kitab al-Maghāzi

13. The Charter of Madina (Mithaq Madina) was an agreement between:

A. Muslims and Jews

B. Muslims and Quraish

C. Muslims and Muhajreen

D. Muslim and Christians

14. The Festival "Diwali" is celebrated by…?

A. Jews

B. Sikhs

C. Christians

D. Hindus

15. The sacred book of Zoroastrians is …?

A. The Bible

B. The Torah

C. The Avesta

D. The Vedas

16. The Book "Muhammad: A Prophet of our Time" is Written by

A. Karen Armstrong

B. Martin Lings

C. Montgomery Watt

D. Marsia Hermanson

17. The Major theme of the book "Al-Milal Wa An-Nihal" is ……

A. Science

B. Comparative Religion

C. Mysticism

D. Philosophy

18. The Hadith Book "Muwatta" is compiled by …….

A. Imam Bukhari

B. Imam Malik bin Anas

C. Imam Tirmadhi

D. Imam Ahmad Bin Hunbal

19. A Famous Muslim Scholar Ibne-e-Kahldun was a……

A- Mufassir

B-Muhaddith

C-Historian

D- Chemist

20. Kīmai-e-Sa'adat is written by:

A- Ibn-e-Rushd
B- Ibn-e-Sina
C- Al-Ghazali
D- Al-Kindi

21. What is meant by Khabar-I-Aziz?

A- Vastly narrated by the people
B- Narrated by one narrators at every point in its Isnād
C- Narrated by two narrators at every point in its Isnād
D- Narrated by more than two narrators at every point in its Isnād

22. The method which is used for the authentication of Sanad is called:

A- Ijma
B- Ilm–e-Riwayat
C- Ilm-e-Dirayat
D- Qiyas

23. Kitab -ul-Shamayel was compiled by ----

A- Imam Trimizi

B- Imam Nisai

C- Imam Abu Hanifa

D-Imam Abu Dawwod

24. How many Hudùd are mentioned in the Quran?

A- 3
B- 4
C- 5
D- 6

25. **In Islamic mode of business "Bai Salam" means:**

A- A contract in which full advance payment is made
B- A contract in which half payment is made
C- A contract in which no payment is made
D- None of the above

Subject Based Subjective Part (25)

سوال نمبر ۱: درج ذیل آیات مبارکہ کا ترجمہ و کریں نیز یہ لکھیں کہ اس آیت سے کونسے اخلاقی ضابطے اخذ کئے جاسکتے ہیں؟ قرآن وسنت سے استدال کریں۔ **(5+5+2=12)**

﴿يَاأَيُّهَا النَّاسُ إِنَّا خَلَقْنَاكُمْ مِنْ ذَكَرٍ وَأُنْثَى وَجَعَلْنَاكُمْ شُعُوبًا وَقَبَائِلَ لِتَعَارَفُوا
إِنَّ أَكْرَمَكُمْ عِنْدَ اللَّهِ أَتْقَاكُمْ إِنَّ اللَّهَ عَلِيمٌ خَبِيرٌ (١٣)﴾

سوال نمبر ۲: (ا) اردو میں ترجمہ کریں اور ترکیب بتائیں۔ **(۰۶)**

۱۔الجامعة كبيرة ۲۔ هذا القلمُ جميل ۳۔ أكلتُ المانجو

(ب) عربی میں ترجمہ کریں۔

۱۔ مسلمان اعتدال پسند۔ ۲۔ طلبہ محنتی ہیں۔

سوال نمبر ۳: ناموسِ رسالت پر قرآن وحدیث سے استدال کریں؟ **(۰۷)**